+/- ZR 30 Ergänzen mit Unterschreitung	25 + _ = 30	_ + 14 = 23
19 + _ = 28	_ + 17 = 21	15 + _ = 22
_ + 9 = 11	13 + _ = 20	_ + 19 = 21

© OLIVIA EBERHARTH

12 + _ = 21	15 + _ = 23	_ + 16 = 22
17 + _ = 24	_ + 18 = 21	11 + _ = 19
_ + 9 = 28	14 + _ = 20	_ + 16 = 24

© OLIVIA EBERHARTH

14 + _ = 19	5 + _ = 11	_ + 9 = 13
26 + _ = 30	_ - 4 = 25	27 - _ = 18
_ - 7 = 21	25 - _ = 19	_ - 5 = 9

© OLIVIA EBERHARTH

30 - _ = 29	28 - _ = 20	_ - 3 = 9
24 - _ = 19	_ - 7 = 15	25 - _ = 16
_ - 8 = 10	26 - _ = 17	_ - 4 = 18

© OLIVIA EBERHARTH

24 - _ = 16	12 - _ = 2	_ - 4 = 7
30 - _ = 20	_ - 4 = 9	29 - _ = 20
_ - 5 = 25	10 - _ = 3	_ - 7 = 22

 © OLIVIA EBERHARTH

2	7	3
9	4	7
	5	9

 © OLIVIA EBERHARTH

19	6	8
7	3	8
9	8	6

 © OLIVIA EBERHARTH

28	6	14
4	29	9
5	6	4

 © OLIVIA EBERHARTH

18	9	22
5	22	9
1	8	12

 © OLIVIA EBERHARTH

30	7	29
10	13	9
8	10	11

 © OLIVIA EBERHARTH